# Velocity Homework 5

Name: _____

Hour: _____ Date: _____

| x vs. t Graph | v vs. t Graph | Written Description | Motion Map |
|---|---|---|---|
| 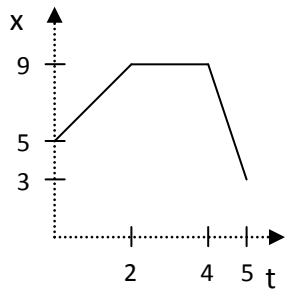 | | | |
| | 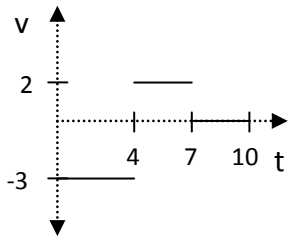 | | |
| 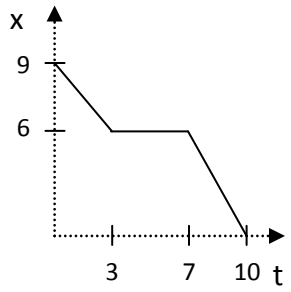 | | | |
| | 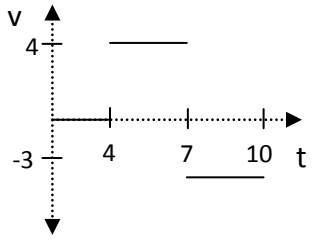 | | |

| x vs. t Graph | v vs. t Graph | Written Description | Motion Map |
|---|---|---|---|
| | | Object starts at the zero line, moves to the right at 2 m/s for 4 seconds. Then, stops for 2 seconds and returns to the initial position in 2 seconds. | |
| | | | 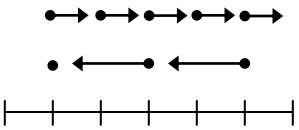 |
| | | Object A starts 10 m to the right of the zero line and moves to the left at 2 m/s for 4 seconds. Object B starts at the zero line and moves to the right at 3 m/s for 4 seconds. | |
| | | | 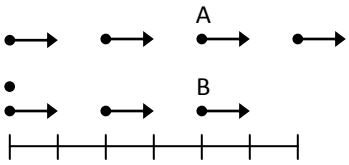 |